담당	1조

Entropy and Information

Feb 7, 2010

Review

$$I = I_0 - S = I_0 - k < \ln p >$$

$$\Delta I = -\Delta S$$

$$F := E - TS$$

$$\Delta F = -P\Delta V - S\Delta T$$

$$G := H - TS$$

$$\Delta G = V\Delta P - S\Delta T$$

Gibbs free energy in chemical reaction

$$A + B \rightarrow C + D$$

$$\Delta G = \Delta G^o + RT \ln \frac{[C][D]}{[A][B]}$$

$$\Delta G^o = -RT \ln [K_{eq}]$$

(K_{eq} : equilibrium constant)

1 The free energy of a living human is in general much larger than that of a dead body. Explain why.
Suppose that the human absorbs energy from the Earth. Show that its free energy cannot increase in this process.

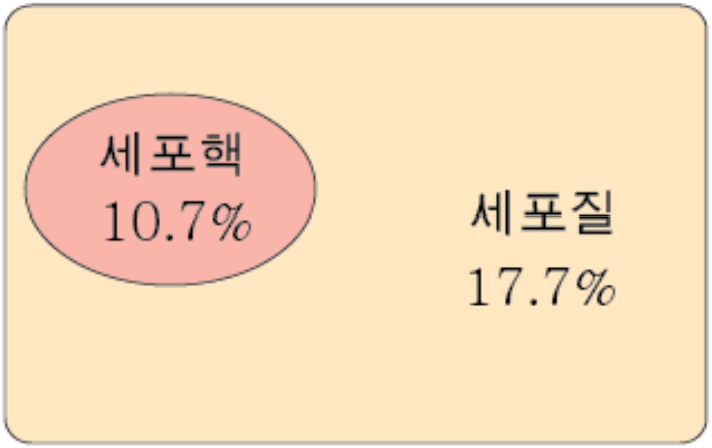

엔트로피 1.00161배 증가

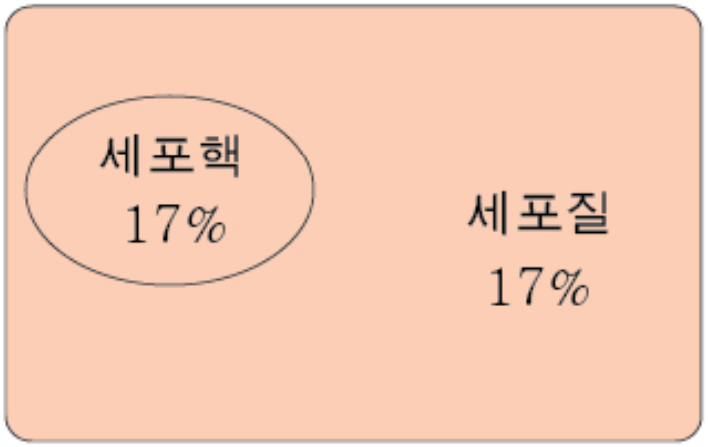

Difference between animal and plant cells

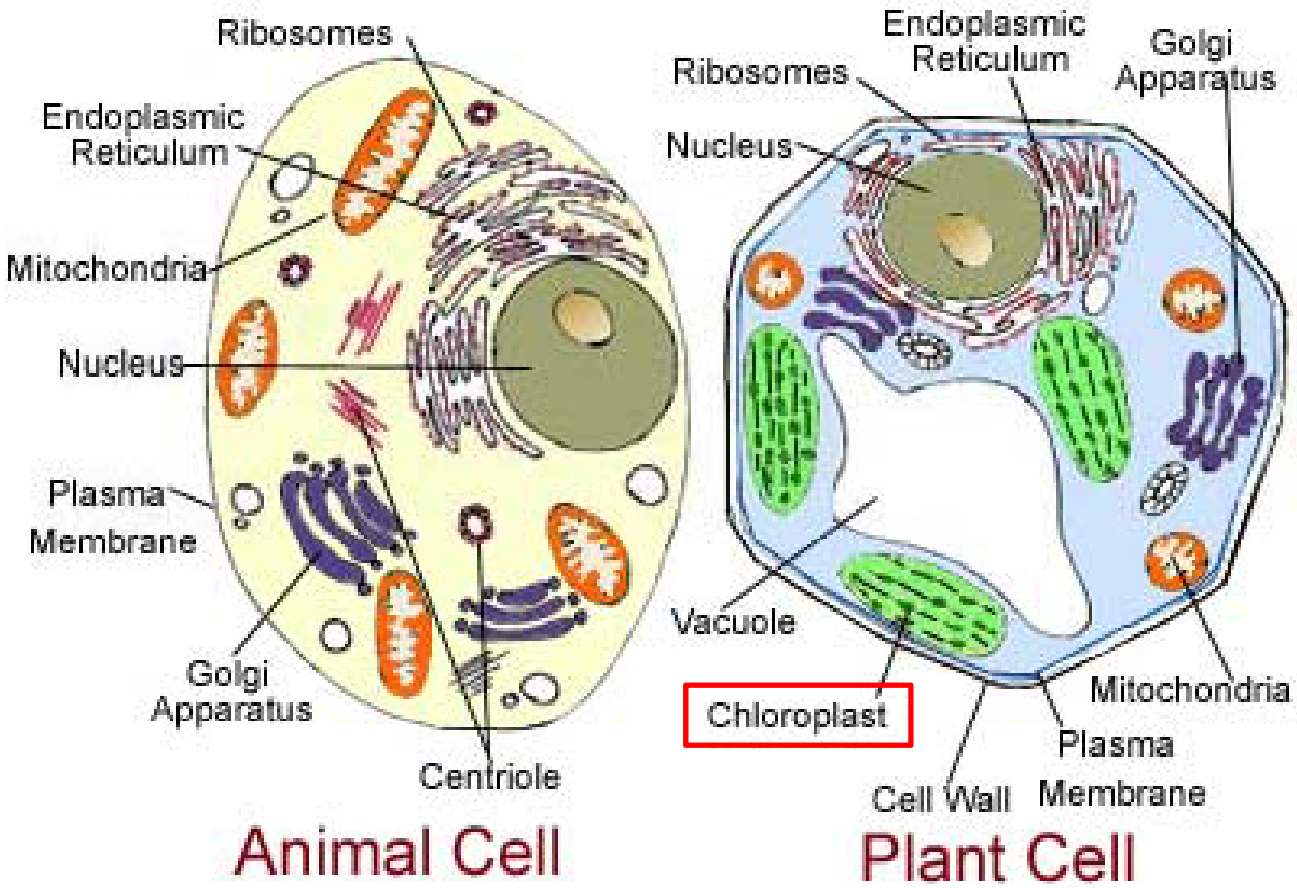

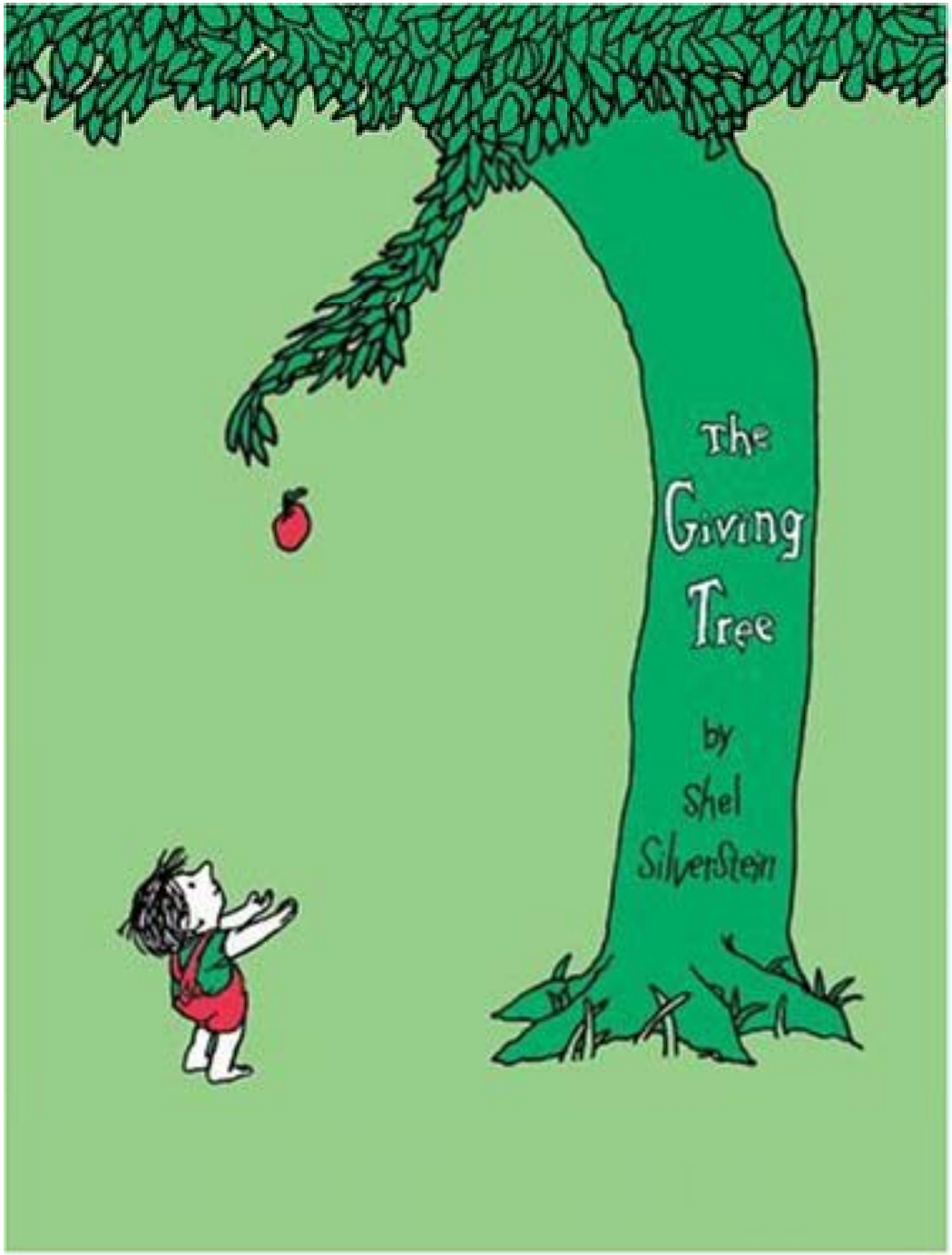
The
Giving
Tree
by
Shel
Silverstein

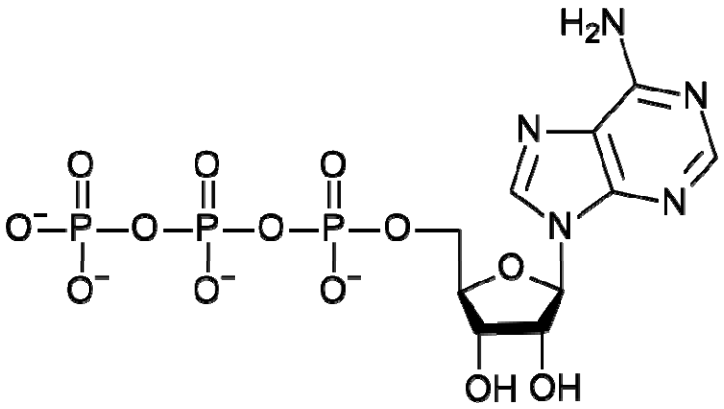

2

In order to live, a human must eat some food. Show that the human can increase her/his free energy by reducing the free energy of food, in the process of absorbing energy from the food.

Digestion of the Glucose

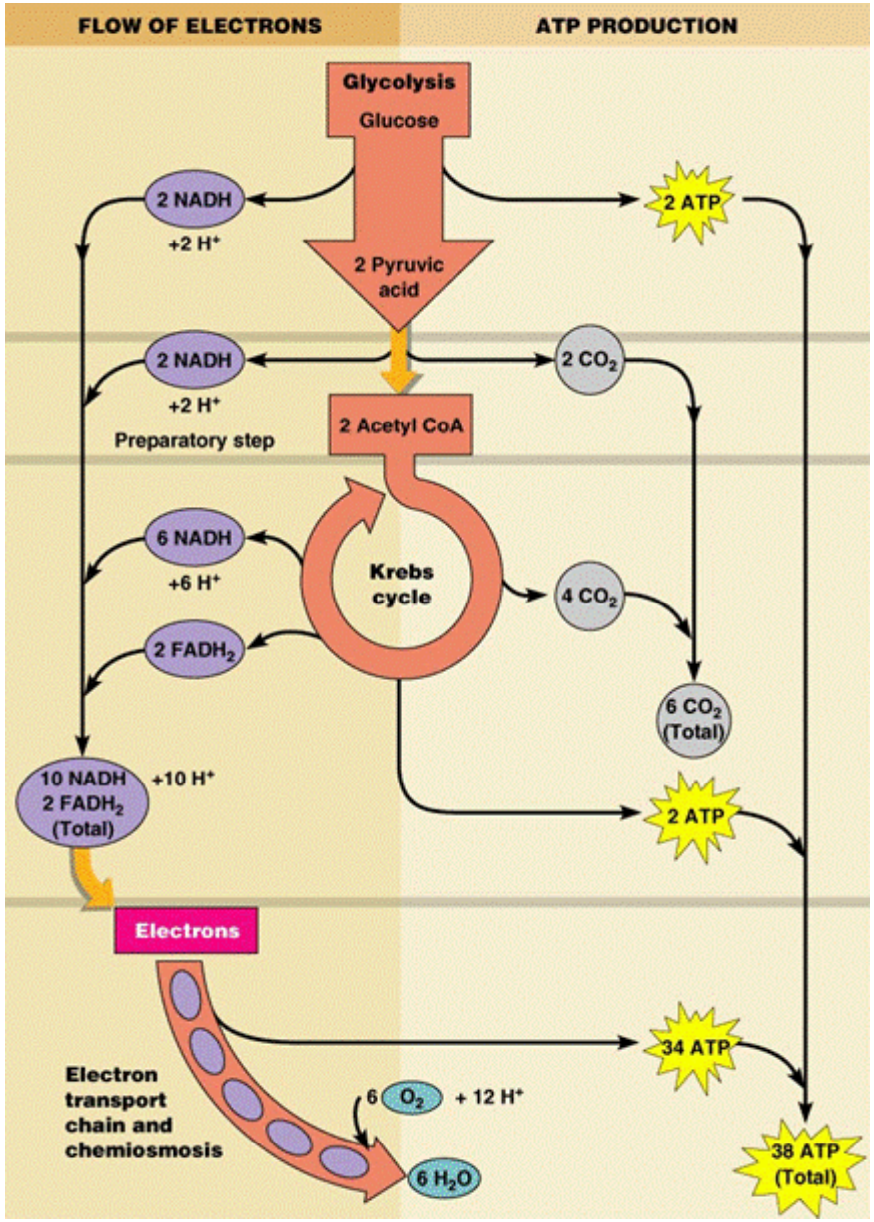

Free energy acquisition during the digestion of glucose

$$C_6H_{12}O_6 + 6O_2 \rightarrow 6CO_2 + 6H_2O$$

$$\Delta G_c = G_p - G_r = -2870 Kj/mol$$

$$C_6H_{12}O_6 + 6O_2 \rightarrow 6CO_2 + 6H_2O + 32ATP$$

$$\Delta G_m = -1893 Kj/mol$$

$$\eta = \frac{\Delta G_{ATP}}{\Delta G_c} \approx 34\%$$

Carbohydrate : 400g/day

Protein : 100g/day

Fat : 50g/day

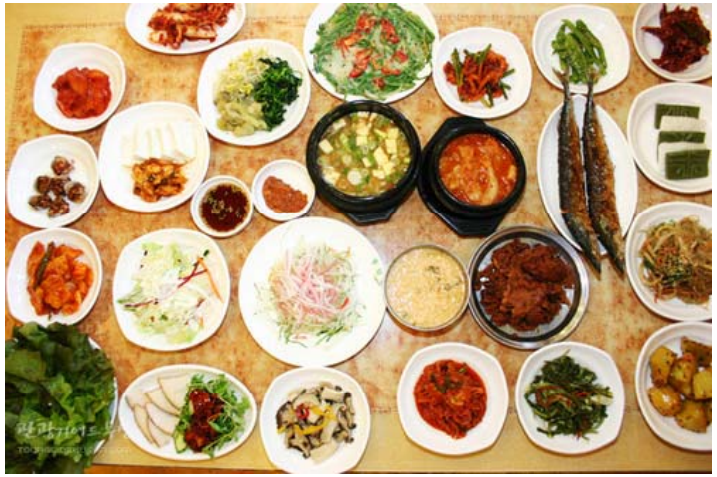

$\Delta G = 3076.65 KJ/day$

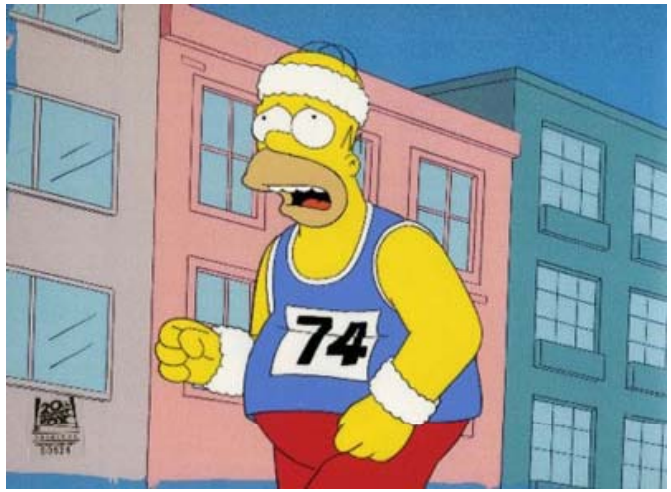

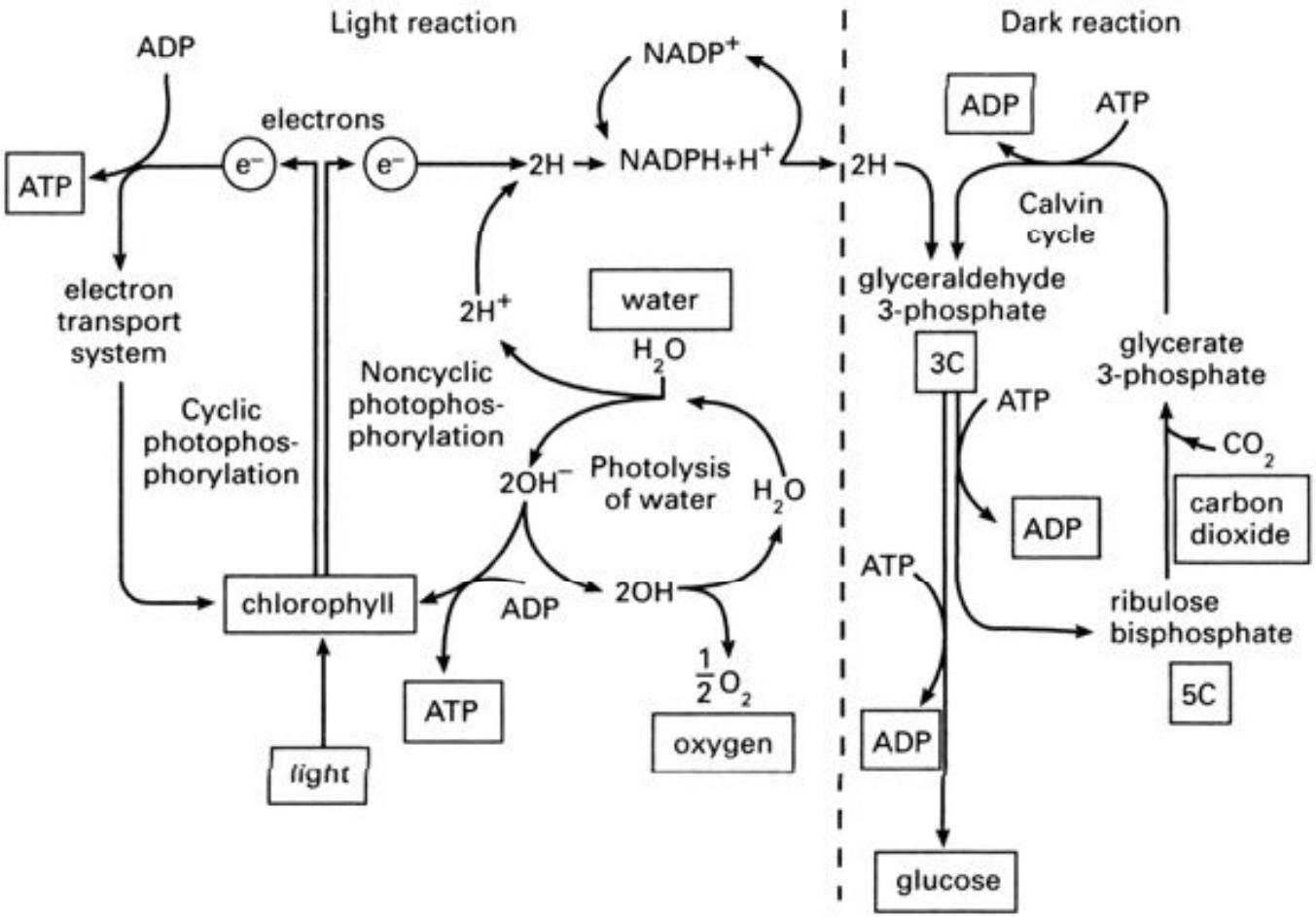

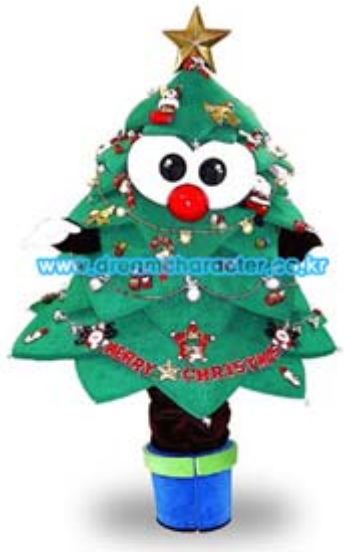

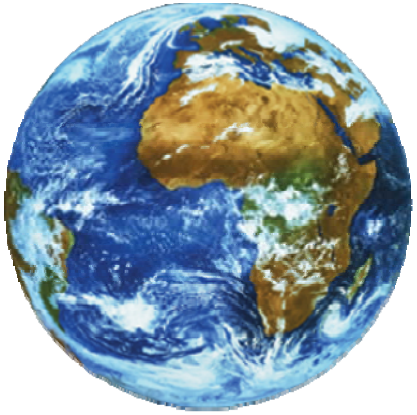

3

Accordingly, what is needed is the food with large free energy, the origin of which is the photo-synthesis of plants. Estimate the maximum possible increase of the free energy of a plant in a day, as it absorbs energy from the sun.

$$6H_2O + 6CO_2 + h\nu \rightarrow C_6H_{12}O_6 + 6O_2$$

$$\Delta G = 2870 KJ/mol$$

ΔG provided by one pine tree per day

$$(CO_2)\ 6.72\times10^{-4} mol/day$$

$$3.21\times10^{2} J/day$$

ΔG provided by all photo-synthetic organism on the Earth per day

$$(CO_2)\ 5.95\times10^{12} mol/day$$

$$2.84\times10^{18} J/day$$ → **약 2700억명**

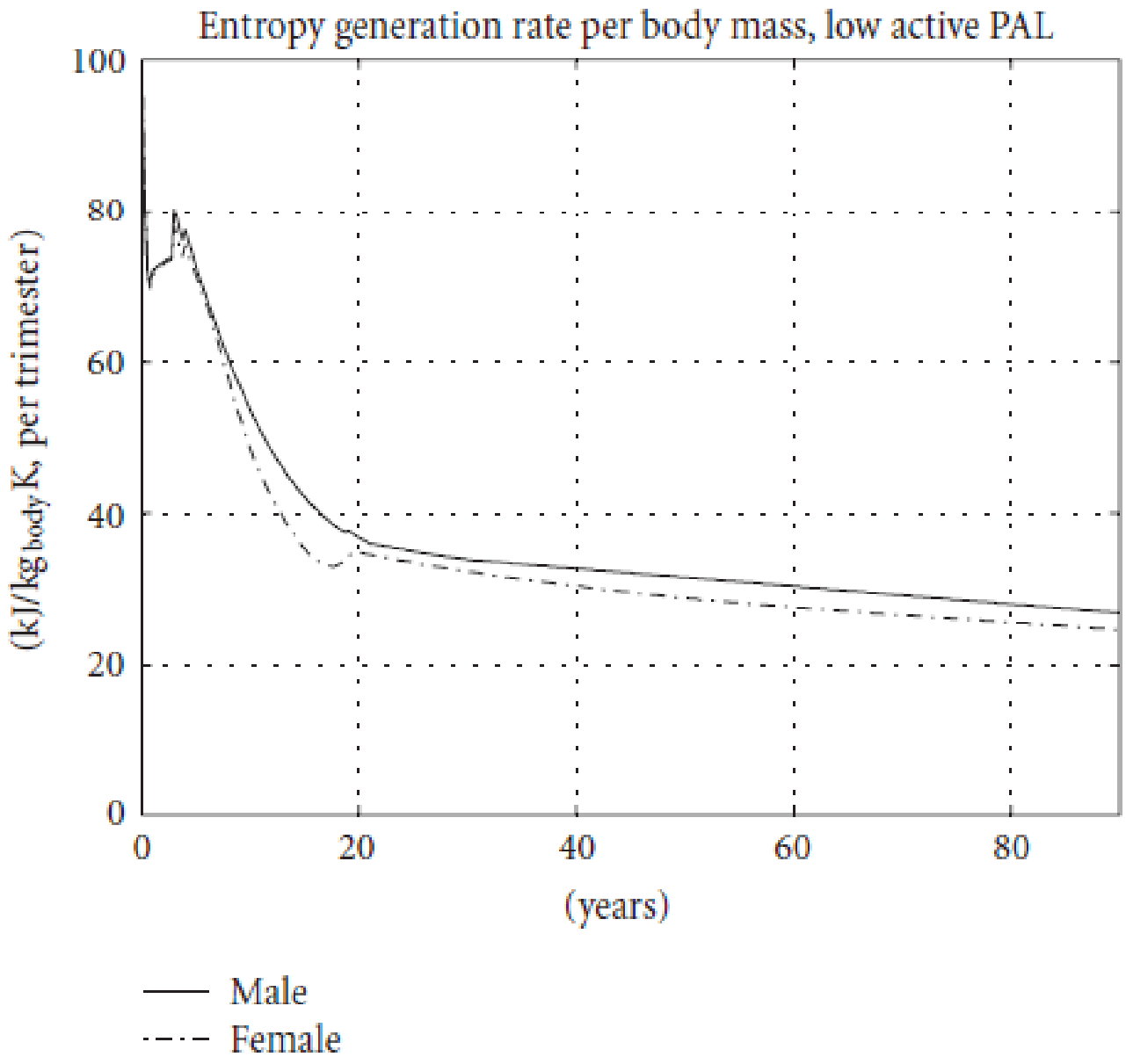

4

Discuss the above process in terms of information transfer. Estimate the information content of a human, and discuss how it varies throughout her/his life.

Entropy generation rate per body mass, low active PAL
100
80
60
40
20
0
0
20
40
60
80
(years)
(kJ/kg body K, per trimester)
Male
Female

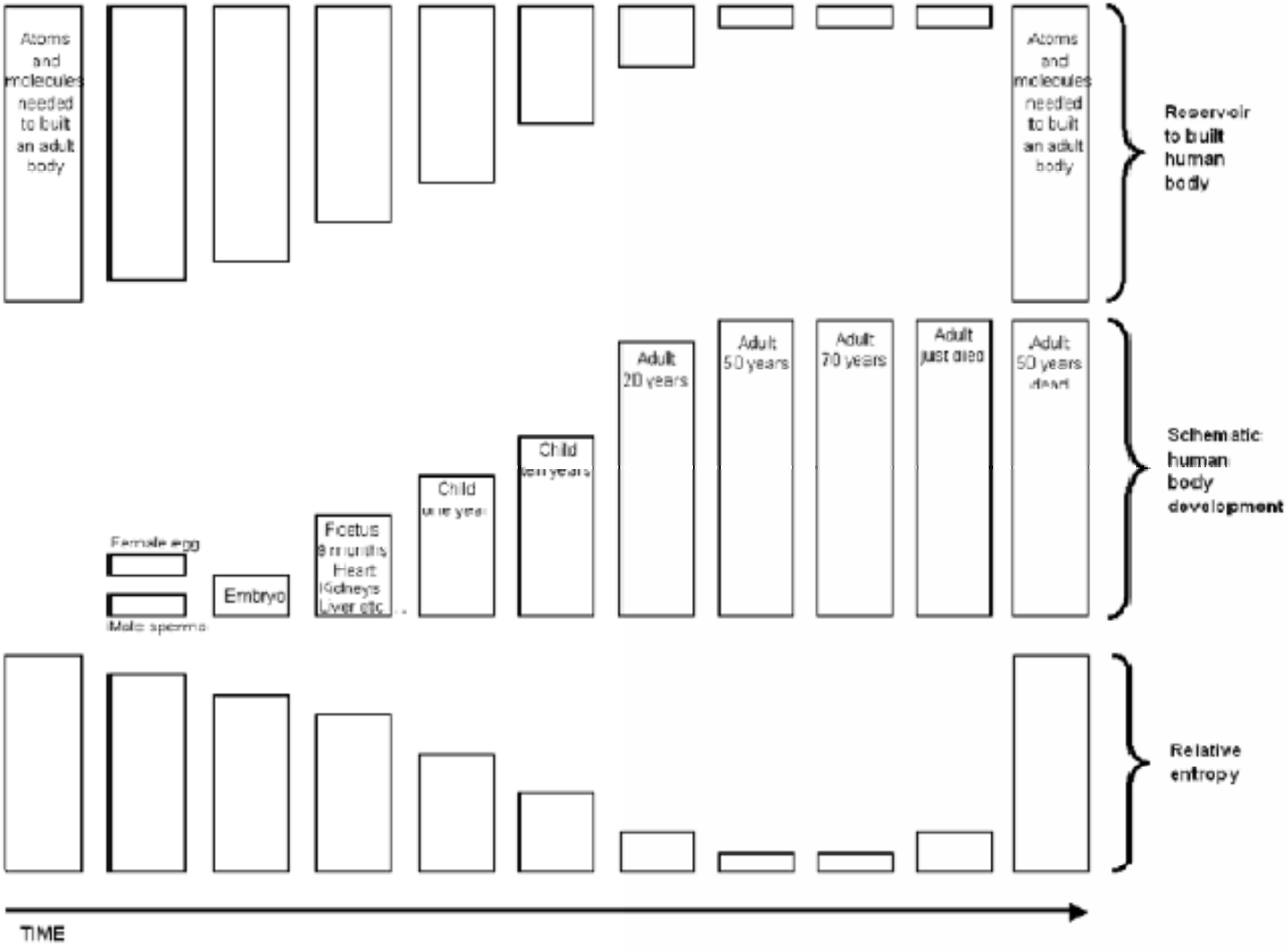
Atoms and molecules needed to built an adult body
Atoms and molecules needed to built an adult body
Reservoir to built human body
Female egg
Male sperm
Embryo
Foetus
Heart
Kidneys
Liver etc
Child
Child
Adult 20 years
Adult 50 years
Adult 70 years
Adult just died
Adult 50 years
Schematic human body development
Relative entropy
TIME

5

Discuss how the information contents of the Earth and the Sun vary

Entropy change

$$\sigma = (4 \bullet \pi^2 \bullet V/45) \bullet (k_B \bullet T/\hbar \bullet c)^3$$

$$d\sigma_L/dt = 0.5 \bullet (4 \bullet \pi^2 \bullet \pi \bullet R_L^2 \bullet c/45) \bullet (k_B \bullet T_s/\hbar \bullet c)^3 \approx 5.6 \bullet 10^{36} s^{-1}$$

$$d\sigma_E/dt = 0.5 \bullet (4 \bullet \pi^2 \bullet 4\pi \bullet R_E^2 \bullet c/45) \bullet (k_B \bullet T_E/\hbar \bullet c)^3 \approx 1.22 \bullet 10^{38} s^{-1}$$

$$d\sigma_{input}/dt = d\sigma_L/dt - d\sigma_E/dt = \boxed{-1.16 \bullet 10^{38} s^{-1}}$$

Entropy change

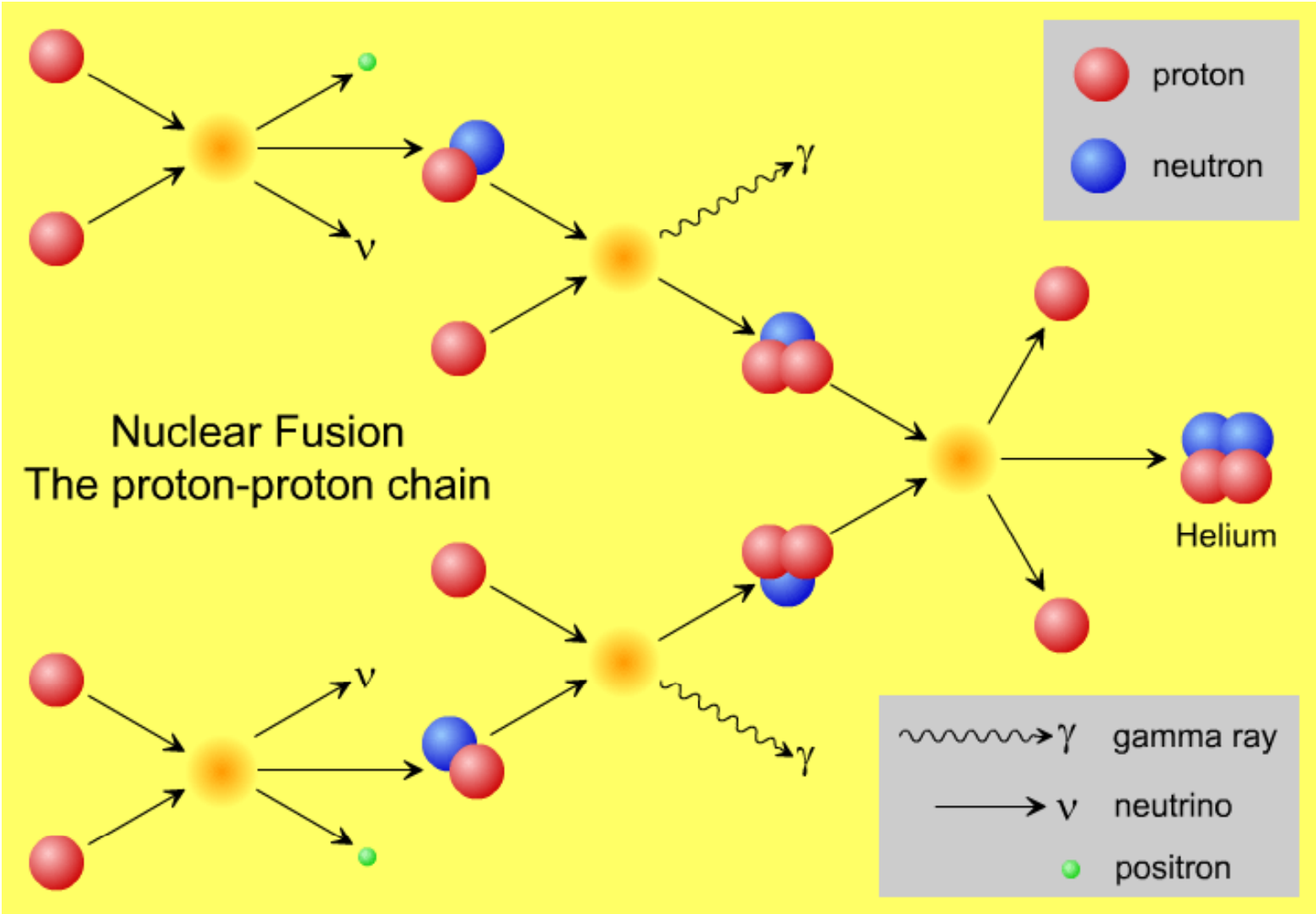

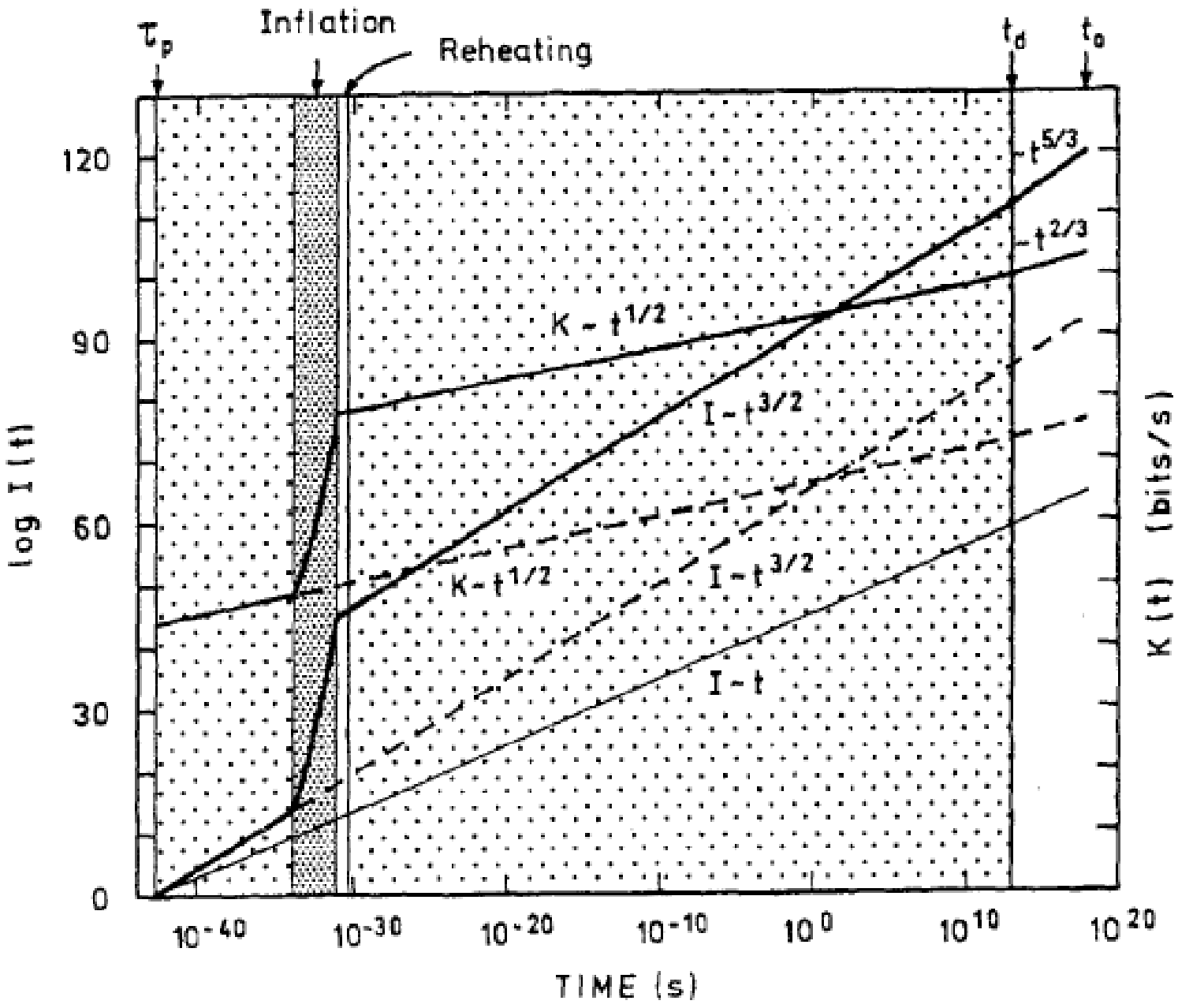

6

Discuss how the information content of the Universe evolves.

τ_p
Inflation
Reheating
t_d
t_o
120
90
60
30
0
log I (t)
K (t) (bits/s)
$t^{5/3}$
$t^{2/3}$
$K \sim t^{1/2}$
$I \sim t^{3/2}$
$K \sim t^{1/2}$
$I \sim t^{3/2}$
$I \sim t$
10^{-40}
10^{-30}
10^{-20}
10^{-10}
10^{0}
10^{10}
10^{20}
TIME (s)